11-12 YEARS | WEEK 61

Brain Games - Number Puzzle

1. Puzzles
2. Puzzles
3. Puzzles
4. Decode the puzzle
5. Decode the puzzle
6. Decode the puzzle
7. Decode the puzzle
8. 100 Chart - Mystery number
9. 100 Chart - Mystery number
10. 100 Chart - Find the missing pieces
11. Cutouts of hundred chart
12. What number am I?
13. What number am I?
14. Hundred chart
15. Solve
16. Find and reach
17. Solve and complete
18. Solve and complete
19. What comes in place of the alphabets
20. Number pyramid

Puzzles

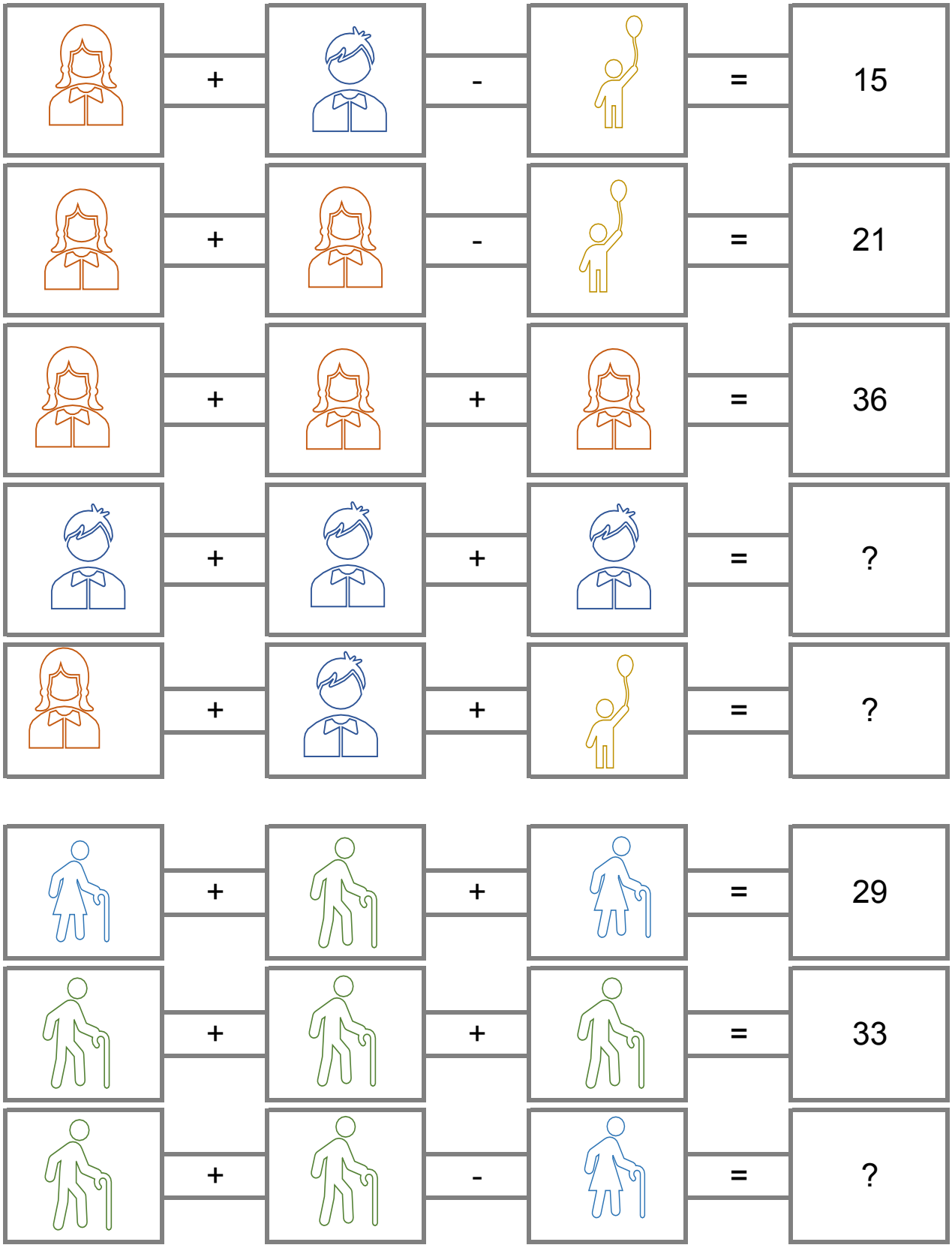

The equations below are with emojis. Solve these equations to find the solutions.

www.printlearncenter.com by

Puzzles

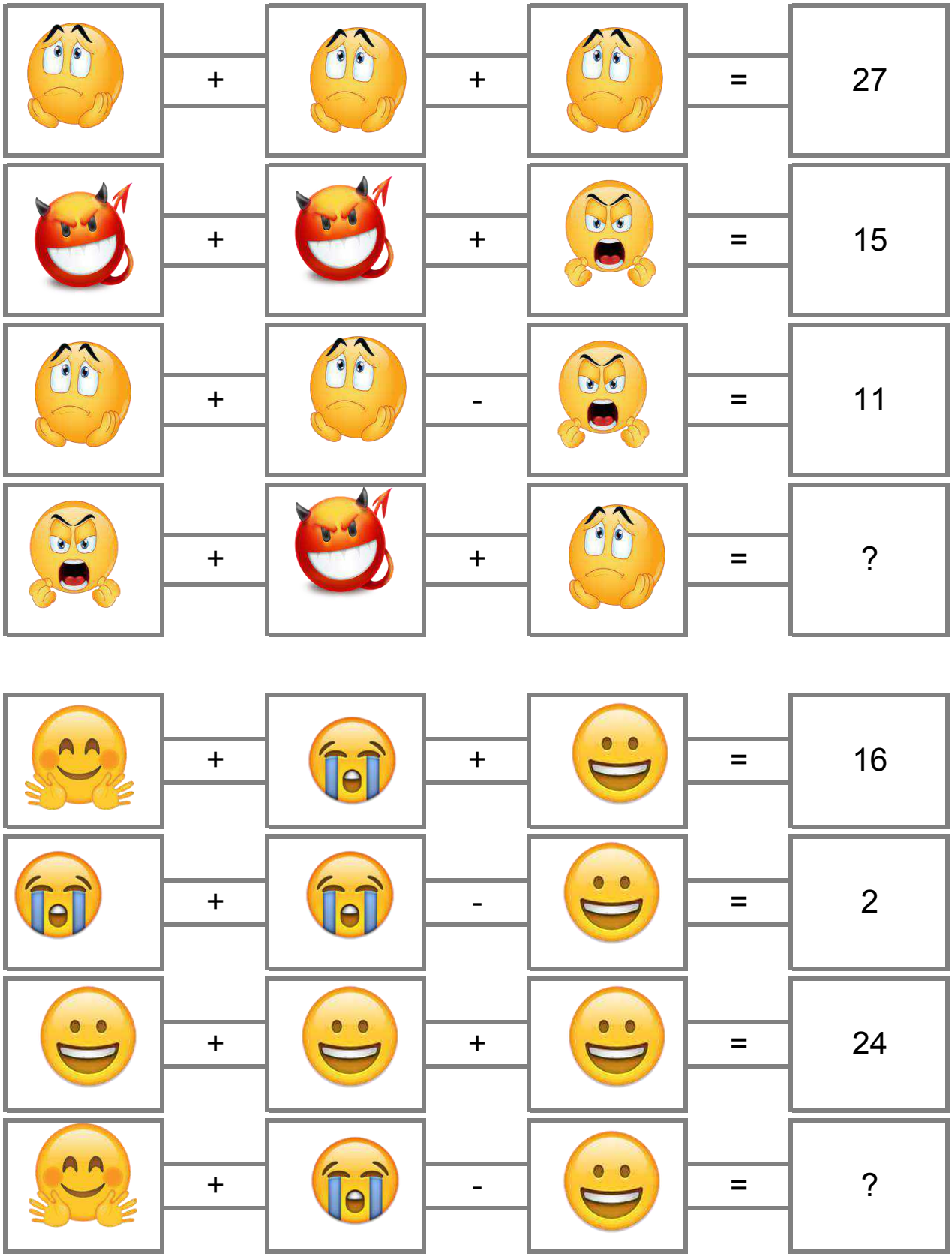

The equations below are with emojis. Solve these equations to find the solutions.

www.printlearncenter.com by

Puzzles

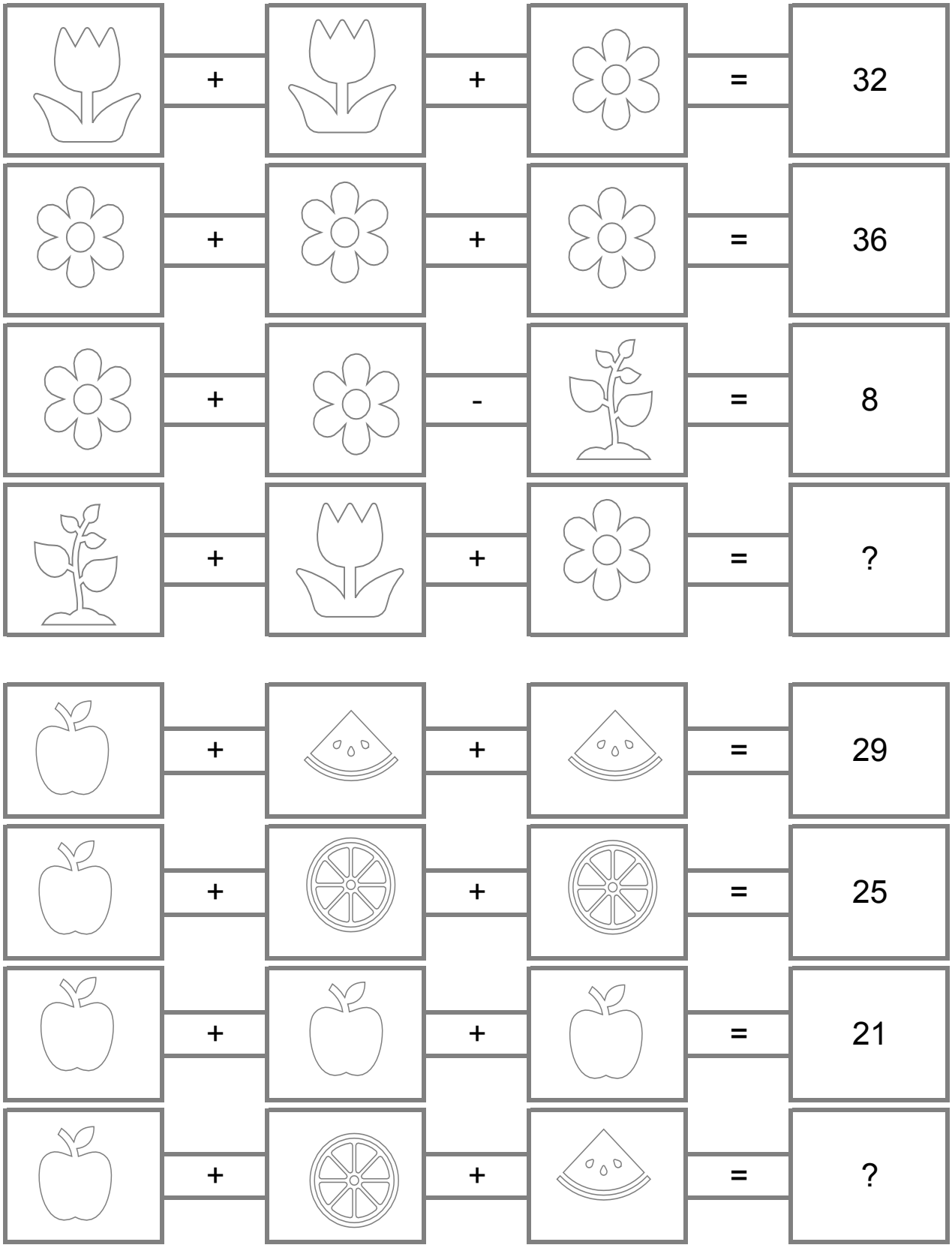

The equations below are with nature elements. Solve these equations to find the solutions.

www.printlearncenter.com by

Access 12,000+ expert-designed worksheets

Subscribe Now!

Explore all Brain Games worksheets